Chapter 2. Bass Clef

In this chapter you will:
1.Write bass clefs
2. Write some low notes
3. Match low notes on the keyboard with notes on the staff
4. Write eighth notes
5. Identify notes on ledger lines
6. Identify sharps and flats on the keyboard
7.Write sharps and flats on the staff
8. Write enharmonic equivalents

date:

2.1 Write bass clefs

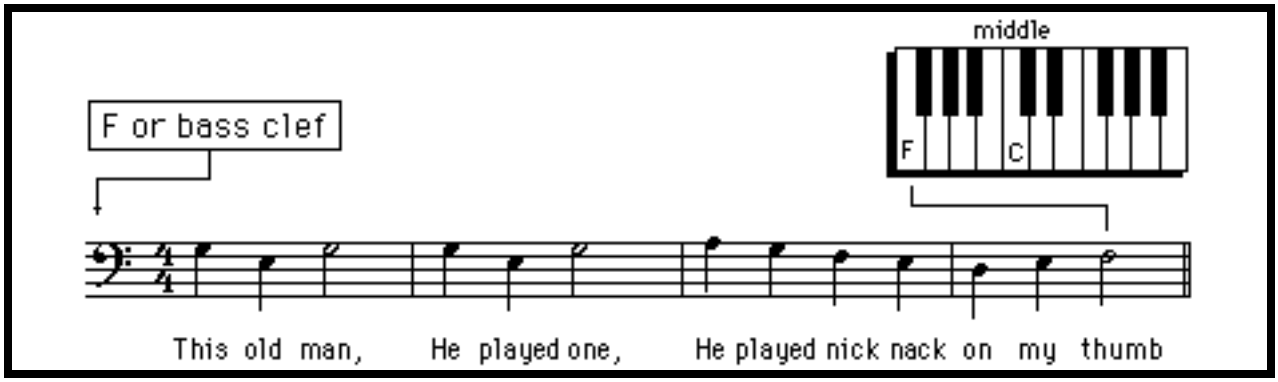

• The symbol at the beginning of the above staff, 𝄢, is an F or bass clef.
• The F or bass clef says that the fourth line of the staff is the F below the piano's middle C. This clef is used to write low notes.

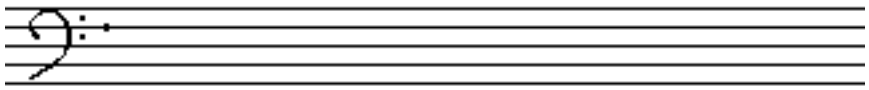

DRAW five bass clefs. After each clef, which itself includes two dots, put another dot on the F line.

2.2 Write some low notes

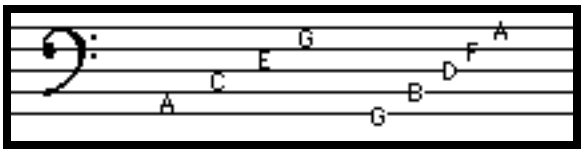

•The notes on the spaces of a staff with bass clef starting from the bottom space are:
A, C, E and G as in All Cows Eat Grass.
•The notes on the lines of a staff with bass clef starting from the bottom line are:
G, B, D, F and A as in Good Boys Do Fine Always.

1.

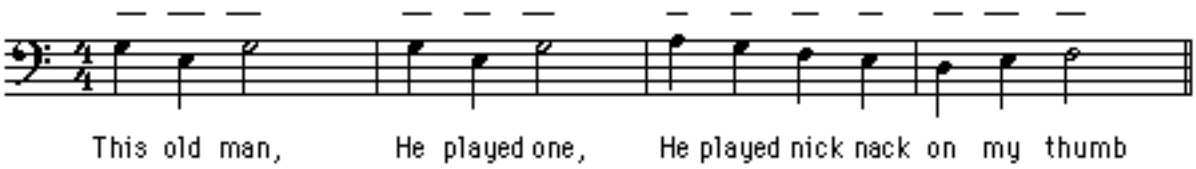

IDENTIFY the notes in the song "This Old Man." PLAY it.

2.

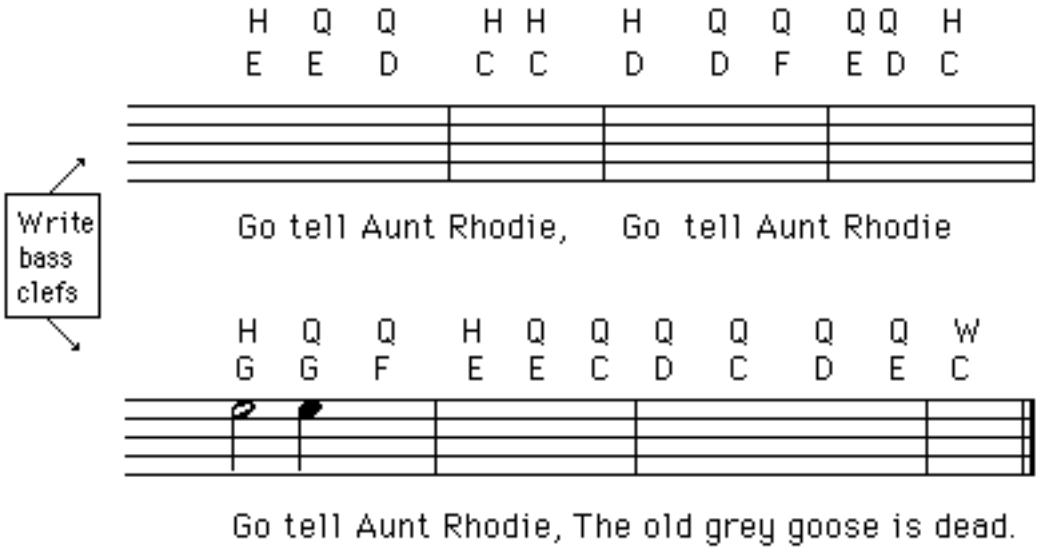

WRITE the notes and bass clefs for the song, "Go Tell Aunt Rhodie"
Q = quarter note H = half note W = whole note

2.3 Match low notes on the keyboard with notes on the staff

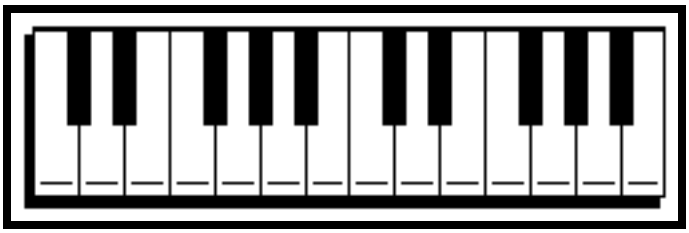

A. Bass clef and the keyboard

1. *WRITE* letters on the white keys of the above keyboard.
2.

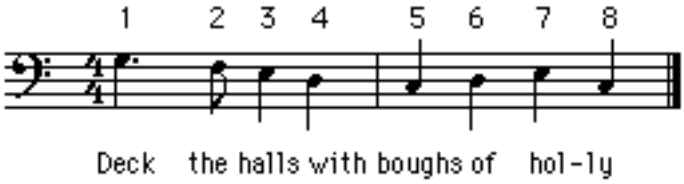

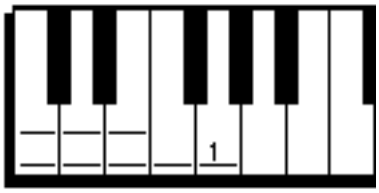

WRITE, on the keyboard below, the number of each note which appears on the staff to the left. Learn to play this phrase.

B. Review

COMPLETE the following sentecnes

1. The phrase for remembering the lines for bass clef is

_____

2. The spaces in treble clef spell

_____

3. The phrase for remembering the lines for treble clef is

_____

4. The phrase for remembering the spaces for bass clef is

_____

C. Practice

GO ONLINE to http://www.classic.musictheory.net/.

1. *SELECT* "Note Trainer" from the "Trainers" menu.
2. *CLICK* "Settings."
3. *HIGHLIGHT* bass clef only; *DRAG* notes to the top and bottom lines.
4. *CLICK* "Settings" again.
5. *REVIEW* treble clef notes as needed.

2.4 Write eighth notes

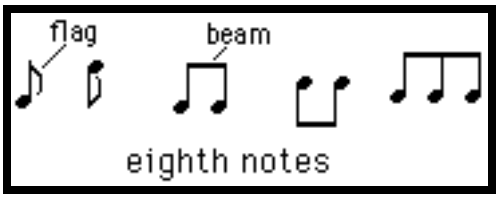

- All the above notes are called eighth notes.
- When there is only a single eighth note, its stem has a flag.
- When two or more eighth notes appear together they are usually connected with a beam.
- Eighth notes are twice as fast as quarter notes. There are usually two eighth notes in one beat. There are eight eighth notes in a whole note.

---

1. *DRAW* these notes:

Eighth note	2 eighth notes connected with a beam	Quarter note	Half note	Whole note

2.

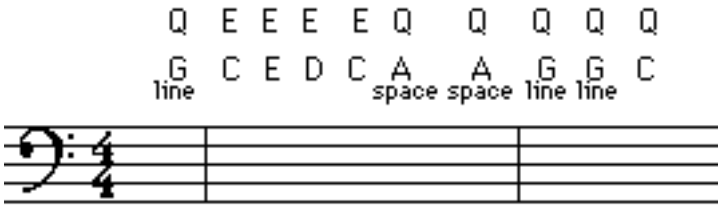

WRITE the notes to "Arkansas Traveler" on the staff below. Connect the eighth notes with a beam.

In the top line E = eighth note and Q = quarter note.

2.5 Identify notes above and below the staff; ledger lines

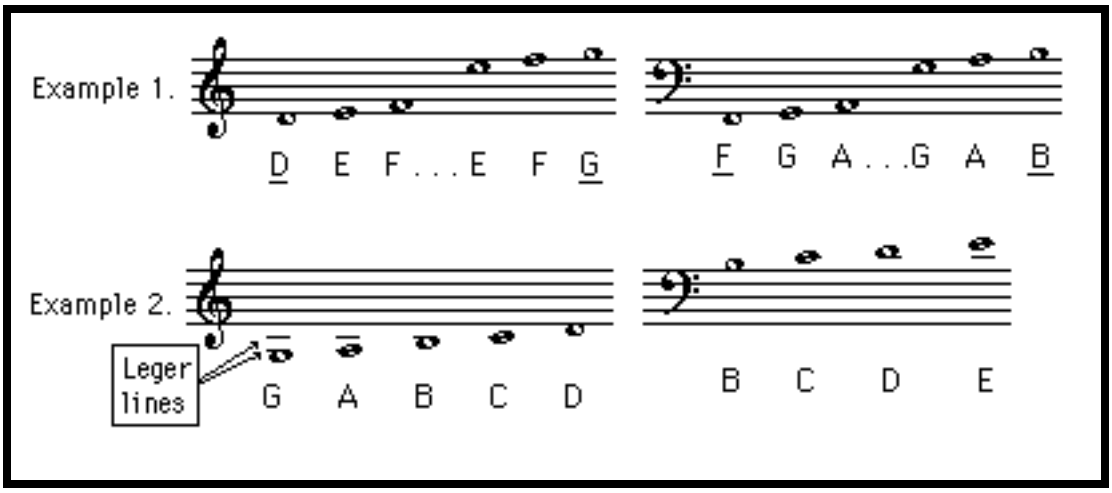

•Notes can be written above and below the staff. Their letter names continue in alphabetical order. See example 1 above.
•Staffs can be extended with ledger lines. Ledger lines are short lines above, below or through notes to show pitches beyond the staff. See example 2.

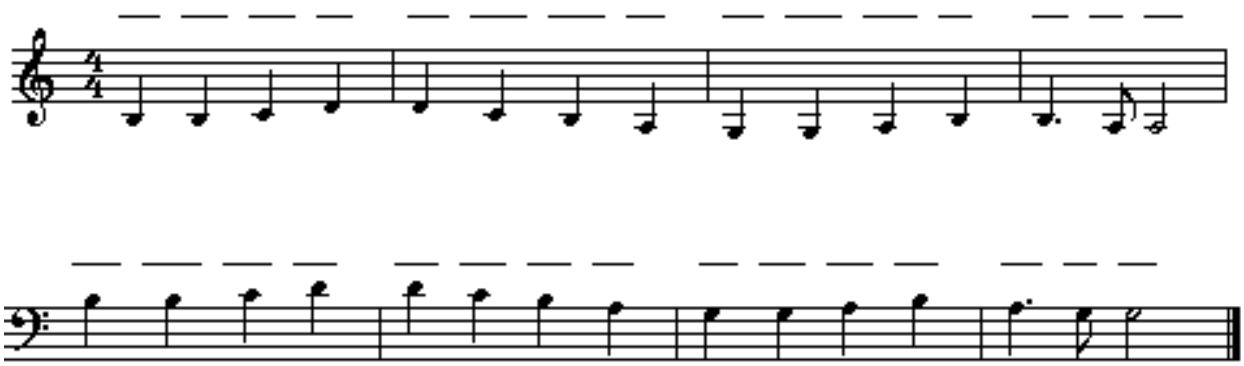

IDENTIFY the notes to Beethoven's "Ode to Joy."

2.6 Identify sharps and flats on the keyboard

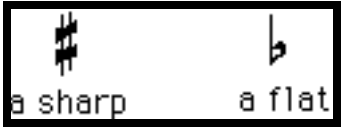

•A sharp, ♯, after a letter name means play the key to the right, or higher, on the keyboard without skipping over any keys, whether black or white. See example 1 below. C♯ is to the right of C.
•If the key to the right is white, give the key a new second name with a sharp. See example 2 below.
•A flat, , after a letter means play the key to the left, or lower, on the keyboard without skipping over any keys, whether black or white.

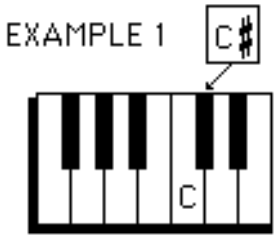

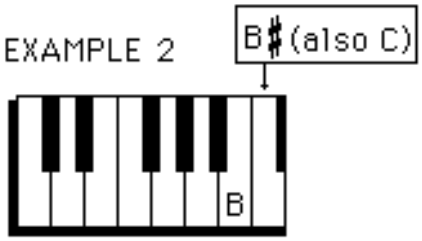

1.

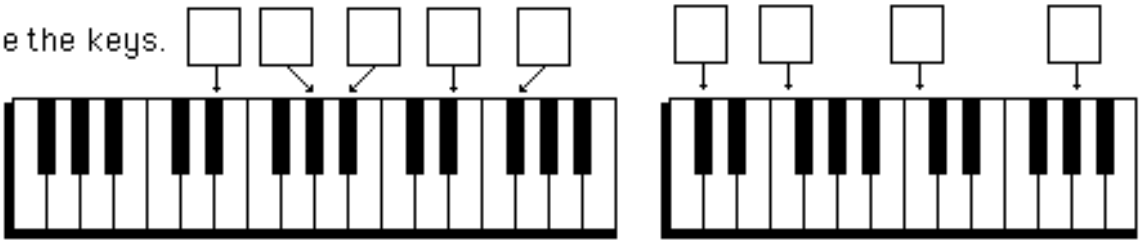

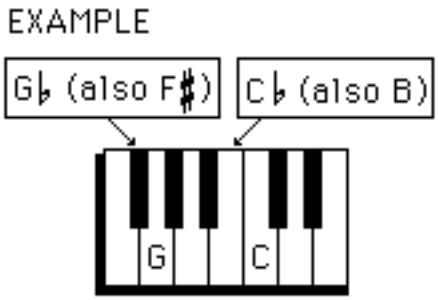

Name the keys.

2.

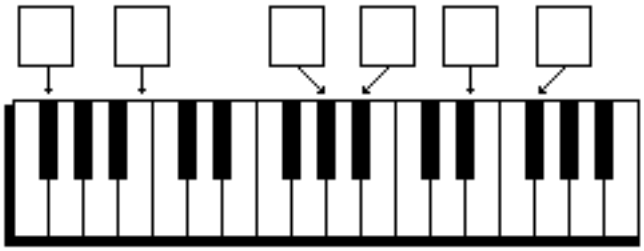

Name the keys with flats.

2.7 Write sharps and flats on the staff

Sharps and flats on the staff.

•When writing sharps and flats with letter names, write the sharp or flat after the letter--C♯.

•When writing sharps and flats with notes on a staff, write the sharp or flat before the note-- ♯♩.

•On the staff, the space in the middle of the sharp or flat should cover the same line or space as the note next to it.

1.

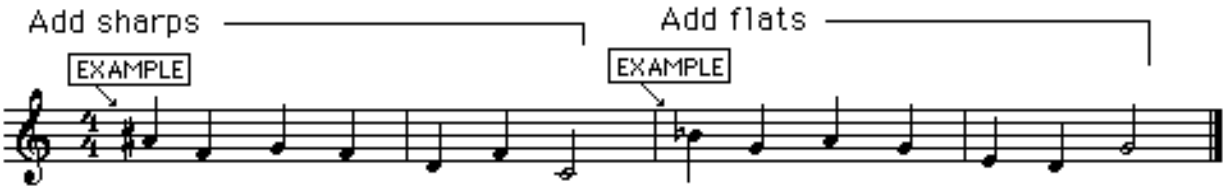

WRITE sharps or flats in front of these notes.

2. *REVIEW*

a. Notes sound _____on the right side of the keyboard.
(higher or lower)

b. Notes sound_____ on the left side of the keyboard.
(higher or lower)

c. A sharp means play the key to the_____on the keyboard.
(right or left)

d. A flat means play the key to the_____on the keyboard.
(right or left)

e. The key for D♯ is to the _____ of D.
(right or left)

f. The key for C♭ is to the_____of C.
(right or left)

g. D♯ sounds _____than D.
(higher or lower)

h. C♭ sounds _____than C.
(higher or lower)

3. *GO ONLINE* to http://www.classic.musictheory.net/.

a. *SELECT* "Keyboard Trainer" from the "Trainers" menu.

b. *CLICK* the "Black Keys" circle so it says "On."

c. *CHOOSE* the correct letters for the highlighted keys.

2.8 Write enharmonic equivalents

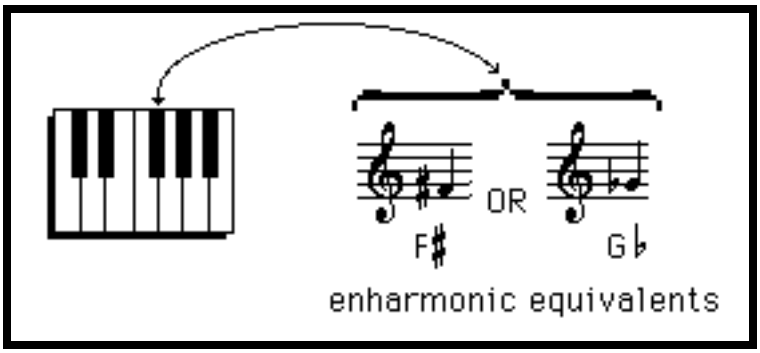

•Each key on the keyboard can be written in at least two different ways on the staff, and can be called by at least two different letter names. Two letter names or two notes on the staff which refer to the same pitch are called <u>enharmonic equivalents</u>.

---

1. *WRITE* enharmonic equivalents for each of these notes:

A♭ ____	B♭ ____	C♭ ____
D♭ ____	D♯ ____	F♯ ____
B♯ ____	C♯ ____	A♯ ____

2.

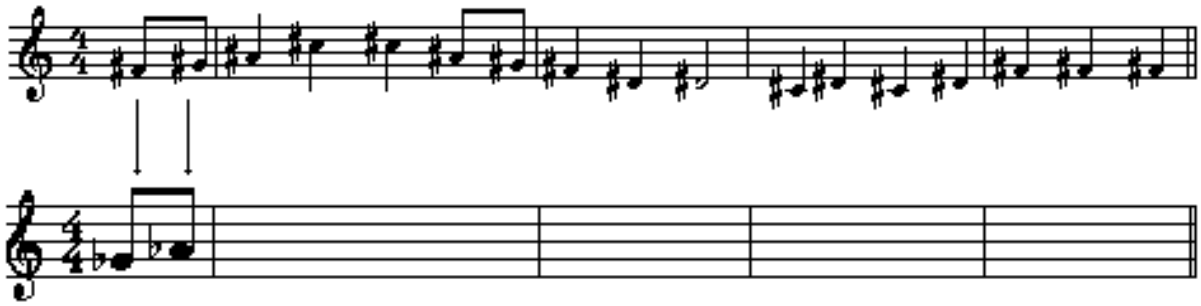

REWRITE the following music using flats instead of sharps.

3. *PLAY* this tune.